R - 17

GUNTUR

DISTRICT COMMON EXAMINATION BOARD

PRE-PUBLIC EXAMINATIONS - II - FEBRUARY - 2016

SOCIAL STUDIES - Paper - II

(English Medium)

PART - A

Class : X] (Max. Marks : 50) [Time : 2.30 Hrs.

Marks : 35 PART-A Time : 2 hrs.

SECTION - I

Note : i) Answer any FIVE of the following questions, choosing atleast two from each group A & B. 5 x 2 = 10

ii) Each question carries 2 marks.

GROUP - A

1. Do you agree with the view that women should confine themselves to pain and suffering of bringing up the children ? Express your views.
2.

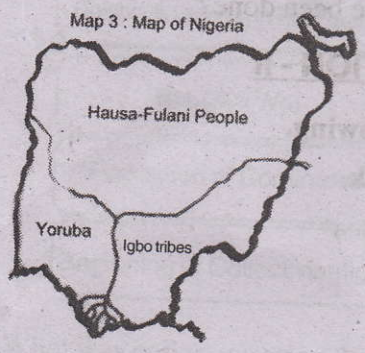

Read the map and answer the questions.

a) Who colonised Nigeria?

b) Which Tribe dominated in Northern Nigeria?

c) Which river flowing in Nigeria?

d) Who founded Nigerian National Democratic Party?

[Turn Over

3. Why 20th century called as "The age of Extremes"?

4. Explain the terms of bipolarity and unipolarity?

GROUP - B

5. How do you think RTI would help in improving and monitoring the work of government?

6. Read the paragraph and comment on it.

I have a dream that my four little children will one day live in a nation where they will not be judged by colour of their skin but the content of their character.

- Dr. Martin Luther King Jr.

7. Identify the major changes in Party system during the second phase of Independence?

8. Do you agree with the view that the constitution should have put an end to all aspects of the caste system instead of just ending untouchbility? How do you think it could have been done?

SECTION - II

Note : **i) Answer any Four of the following.** **4 x 1 = 4**

ii) Each question carries 1 Mark.

9. What was "Zionist movement" ?

10. What is Lok Adalat ?

11. What is Policy Paralysis ?

12. What was Enabling Act ?

13. Write about 'New Democracy' ?

14. Expand UNICEF.

[Contd.... 3rd

SECTION - III

Note : **i) Answer any FOUR of the following questions, choosing atleast two from each group A & B.** **4 x 4 = 16**

ii) Each question carries 4 Marks

GROUP - A

15. How were workers and peasants moblised during the last years of freedom struggle?

16. What are the causes of the two world wars?

17.

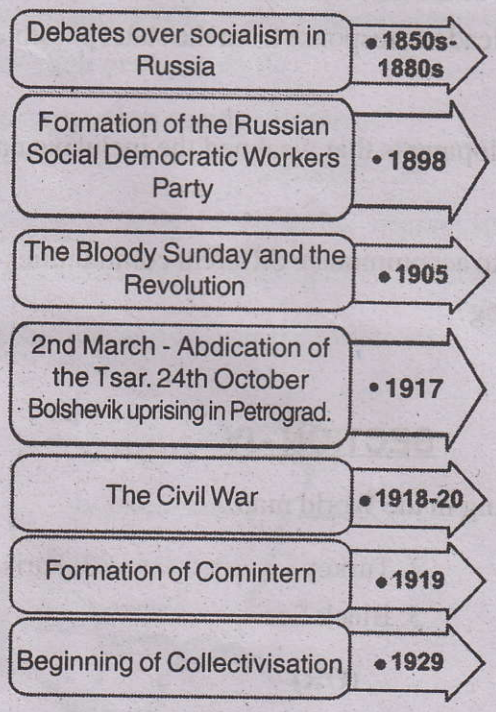

Observe the timeline and answer the questions.

a) What was collectivisation ?

b) In which country civil war taken place ?

c) What happend in 1917 ?

d) In which year social democratic workers party was formed?

18. After overthrow of monarchy, China had two different types of regimas. How were they similar or different?

GROUP - B

19. How has the constitution defined and changed political Institutions in the country?

20. What measures of Indira Gandhi are called 'left turn'? How do you think this is different from policies of previous decades?

21. Here are list of items that you can use for making a table on social movements. Find out similarities and differences amongst the movements.

    Main area of focus of the movement; location; main demands; modes of protest; important leaders, response from the state; possible impact of the society.

22. What are the developments that weakned the inclusive nature of Indian polity?

    How is the ability to accommodate different communities and regional aspirations changing?

SECTION - IV

23. Locate the following in the World map. **5 x 1 = 5**

A) 1. Cuba 2. Turkey 3. Paris
4. Libya 5. Black Sea

(OR)

B) 1. Germany 2. Bombay 3. Belgrade
4. Alaska 5. Holand

Regd. No. [ ]

GUNTUR

R - 17 (A)

Marks : [ ]

DISTRICT COMMON EXAMINATION BOARD

PRE-PUBLIC EXAMINATIONS - II - FEBRUARY - 2016

SOCIAL STUDIES - Paper - II

(English Medium)

PART - B

Class : X] **(Max. Marks : 15)** **[Time : $\frac{1}{2}$ Hr.**

I. Choose the correct answer and write the letter in the brackets. **20 x $\frac{1}{2}$ = 10**

1. Leader of Cuba [ ]
   a) Lumumba b) Fidel Castro
   c) Che Guevera d) S. Allande
2. Formation of TDP in [ ]
   a) 1982 b) 1983 c) 1990 d) 1980
3. Cold war between [ ]
   a) USA, USSR b) USA, UK
   c) UK, USSR d) India, Pakistan
4. League of Nations set up by [ ]
   a) Woodro Wilson b) Roosevelt c) Churchil d) Stalin
5. October Revolution took place in [ ]
   a) America b) England c) Russia d) China
6. Magnitogorsk is a [ ]
   a) Neuclear plant b) Gold mine
   c) Steel Plant d) Arms Factory
7. Secret police of Germany [ ]
   a) CIA b) CID c) Gestopo d) Nazis
8. The parliament of Japan [ ]
   a) Congress b) Duma
   c) DIET d) Reichstag

[Turn Over

9. Long march led by [ ]
   a) Mao Zedong b) Sun Yet - Sen
   c) Chaiang Kai - Shek d) None of these

10. Vietnam ruled by [ ]
   a) England b) Japan c) USA d) France

11. Key person of Pan Africanism [ ]
   a) Herbert Macaulay b) Nnamdi Azikiwe
   c) Kwame Nkrumah d) Ken Saro Wiwa

12. 'Quit India' call given by [ ]
   a) Mahatma Gandhi b) Jawaharlal Nehru
   c) Subhash Chandra Bose d) Vallabhai Patel

13. Switzerland women got the right to vote in [ ]
   a) 1955 b) 1970 c) 1946 d) 1971

14. The successer of Nehru [ ]
   a) Indira Gandhi b) Lal Bahdur Shastri
   c) Rajiv Gandhi d) Moraji Desai

15. Shiv sena is a political party in the state [ ]
   a) Delhi b) Karnataka
   c) Maharastra d) Madhya Pradesh

16. The 6th President of India [ ]
   a) Rajendra Prasad b) Neelam Sanjeeva Reddy
   c) S. Radha Krishnan d) APJ Abdul Kalam

17. Dalai Lama belonged to [ ]
   a) Tibet b) China c) India d) Japan

18. Shimla agreement between [ ]
   a) India, China b) India, Russia
   c) Pakistan, China d) India, Pakistan

[Contd.... 3rd

19. Silent valley movement in the state of [ ]
    a) Tamilnadu b) Utterakhand
    c) A.P. d) Kerala

20. This information is not accessible [ ]
    a) Education b) Health
    c) Military d) Finance

II. Fill in the blanks. $5 \times \frac{1}{2} = 2\frac{1}{2}$

21. The last viceroy of India .....

22. The Draft constitution contains..... articles.

23. Demolition of Babri Masjid in the year .....

24. ..... is Chief Justice of Supreme Court.

25. Expand CCP .....

III. Match the following. $5 \times \frac{1}{2} = 2\frac{1}{2}$

A		B
26. Juvenile Justice Act	( )	a) Russia
27. Ho Chi Minh	( )	b) 1956
28. Tsar Nicholas II	( )	c) Subhas Chandra Bose
29. Neil Armstrong	( )	d) 1986
30. Indian National Army	( )	e) M.S. Khan
		f) Vietnam
		g) Fascism
		h) Moon